GUÍA N°5 DE MATEMÁTICA

Profesora: Viviana Jara	**Curso:** 1° A	**Fecha:** Miércoles 06 de mayo 2020

Objetivo:

- Leer y escribir los números del 1 al 10 .

Contenidos:

- Números naturales del 0 al 10

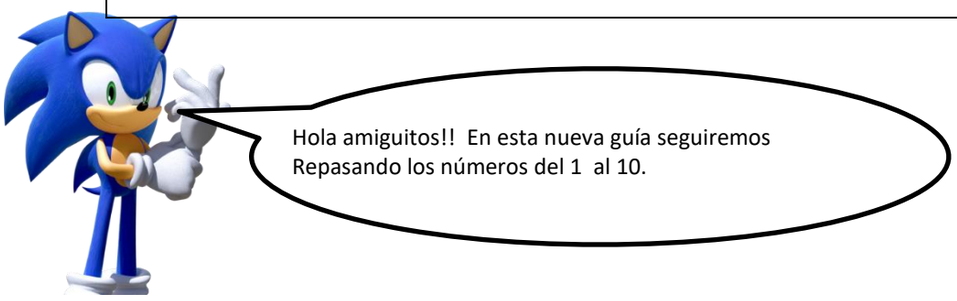

1.- Observa y escribe la cantidad de animales en cada recuadro.

Escribe.

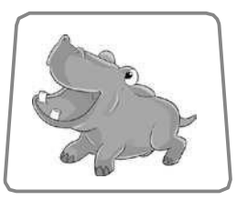

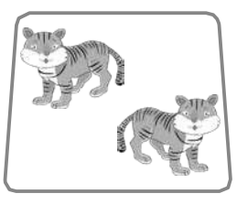

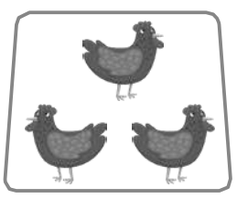

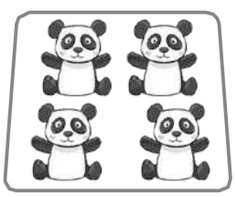

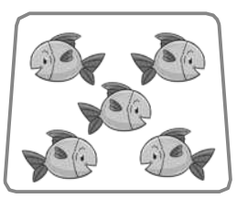

Escribe.

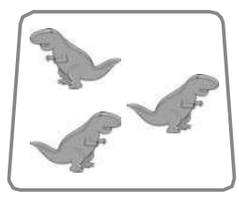

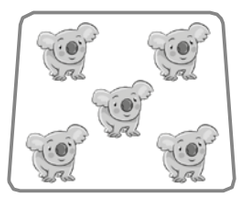

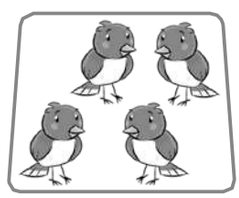

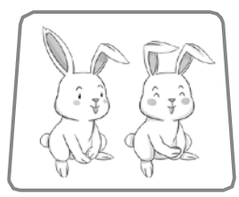

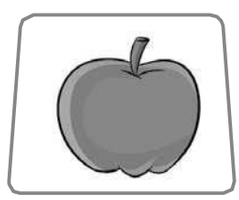

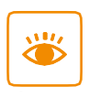

Lee

1	2	3	4	5
uno	dos	tres	cuatro	cinco

2.- Une con una línea la cantidad de elementos con el número que le corresponde:

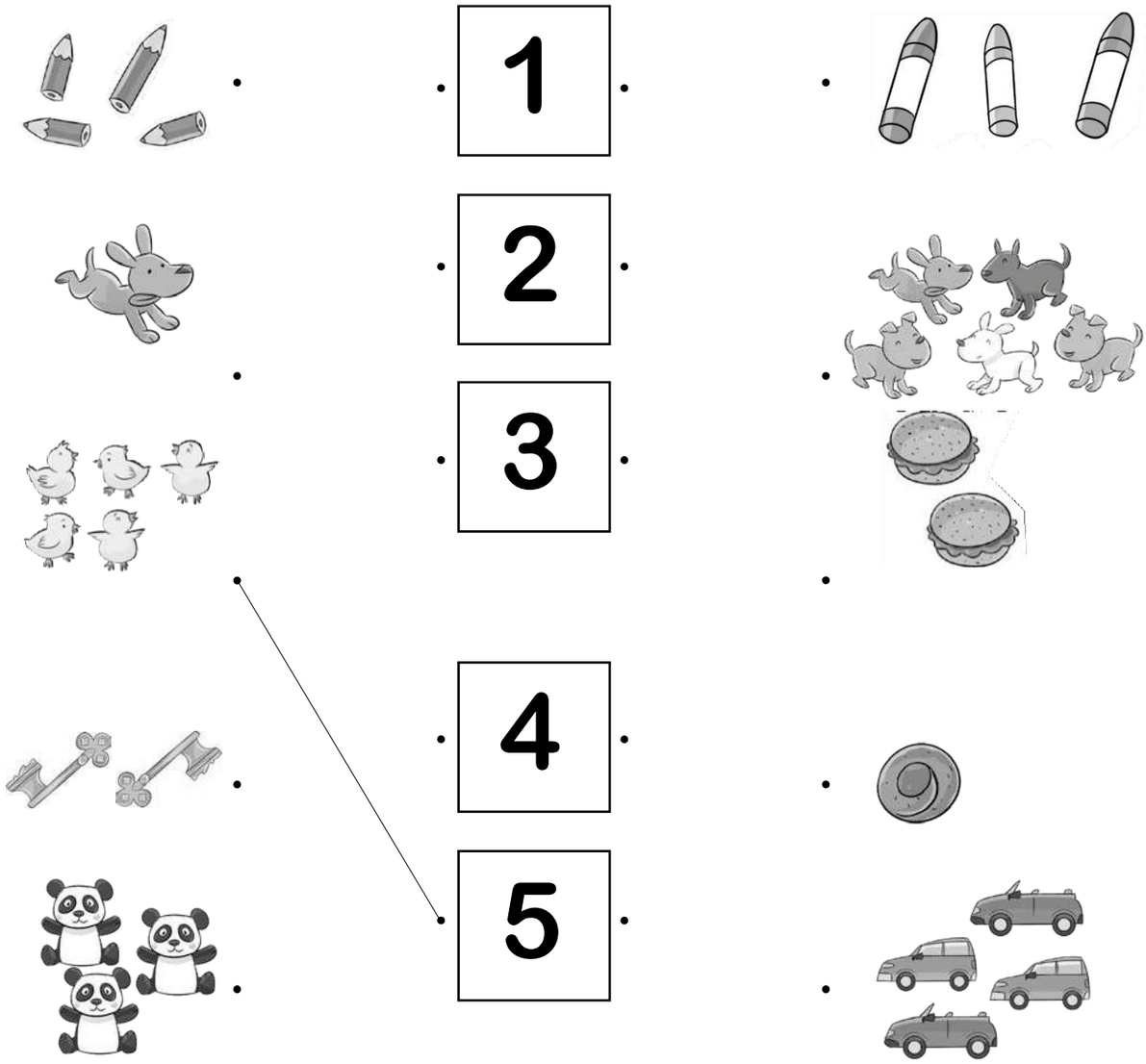

Escribe

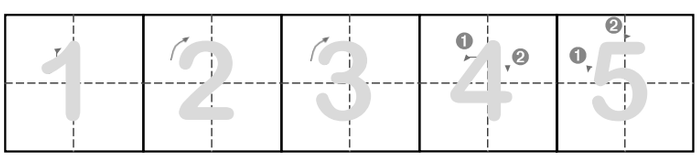

3.-

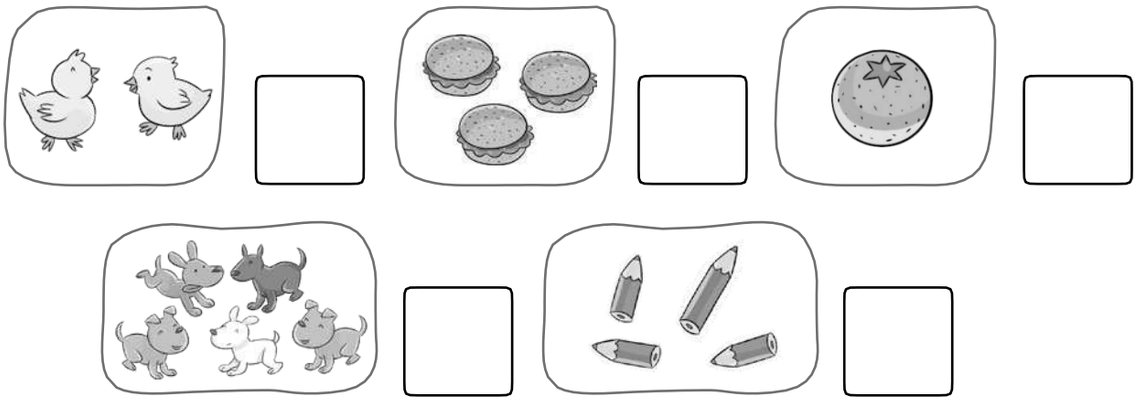

Observa y escribe la cantidad de elementos que hay en cada conjunto

- ¿ Cuántos hay?

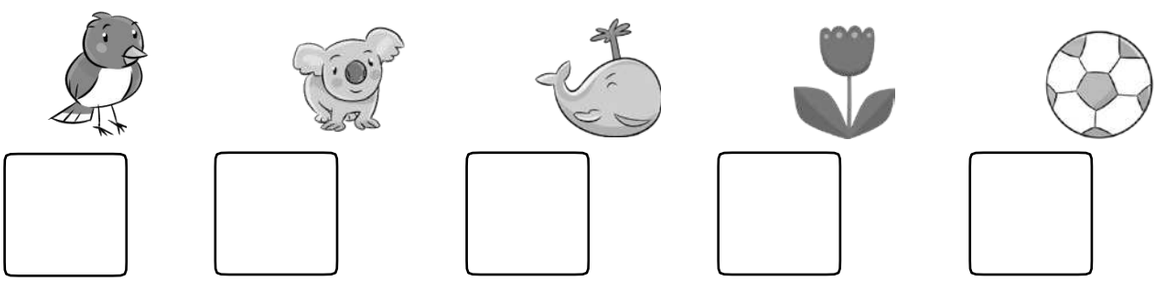

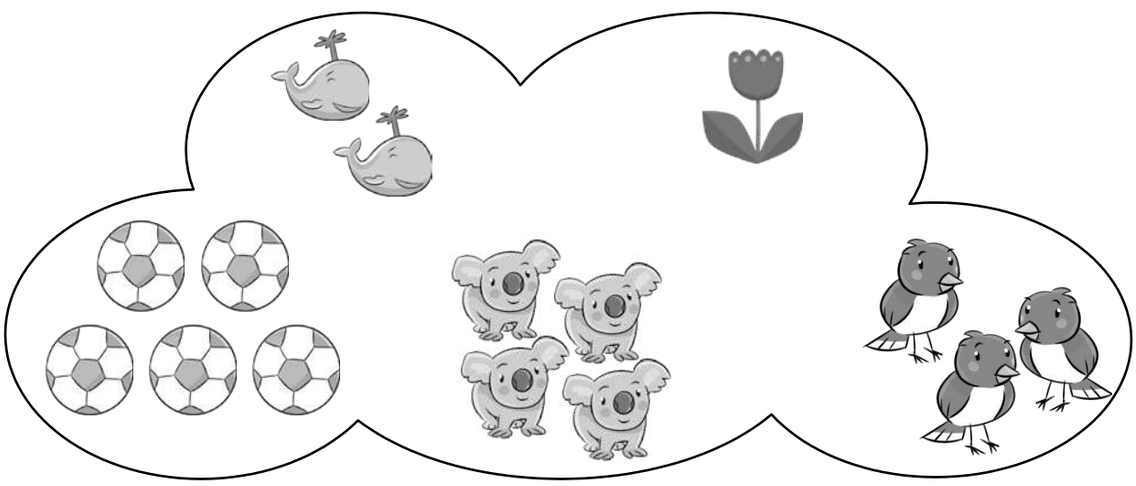

- ¿ Cuántos hay?

4.-

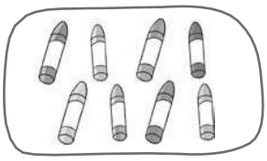

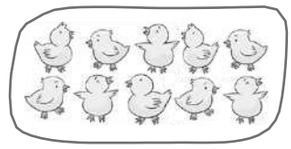

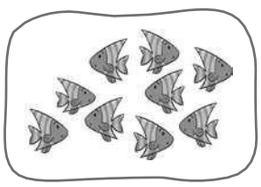

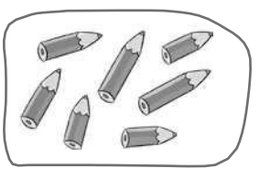

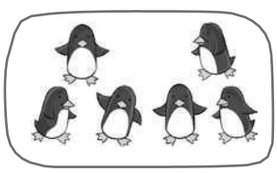

Une con una línea la cantidad de elementos o cubos con el número que le corresponde:

6 **7** **8** **9** **10**

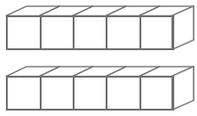

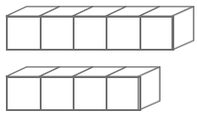

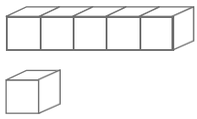

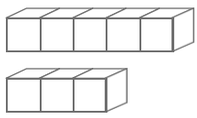

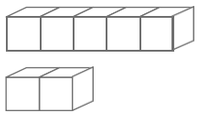

Escribe

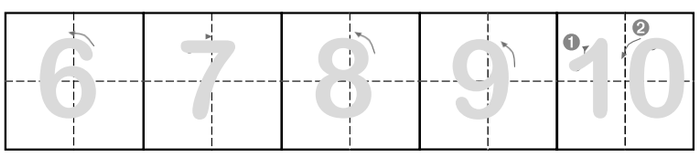

Buen trabajo!!!
Nos vemos en una próxima aventura con los números.

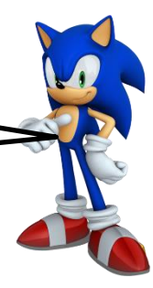